8-1 邊和角

二年　班　號
姓名：

跟著圖形規律找出口。

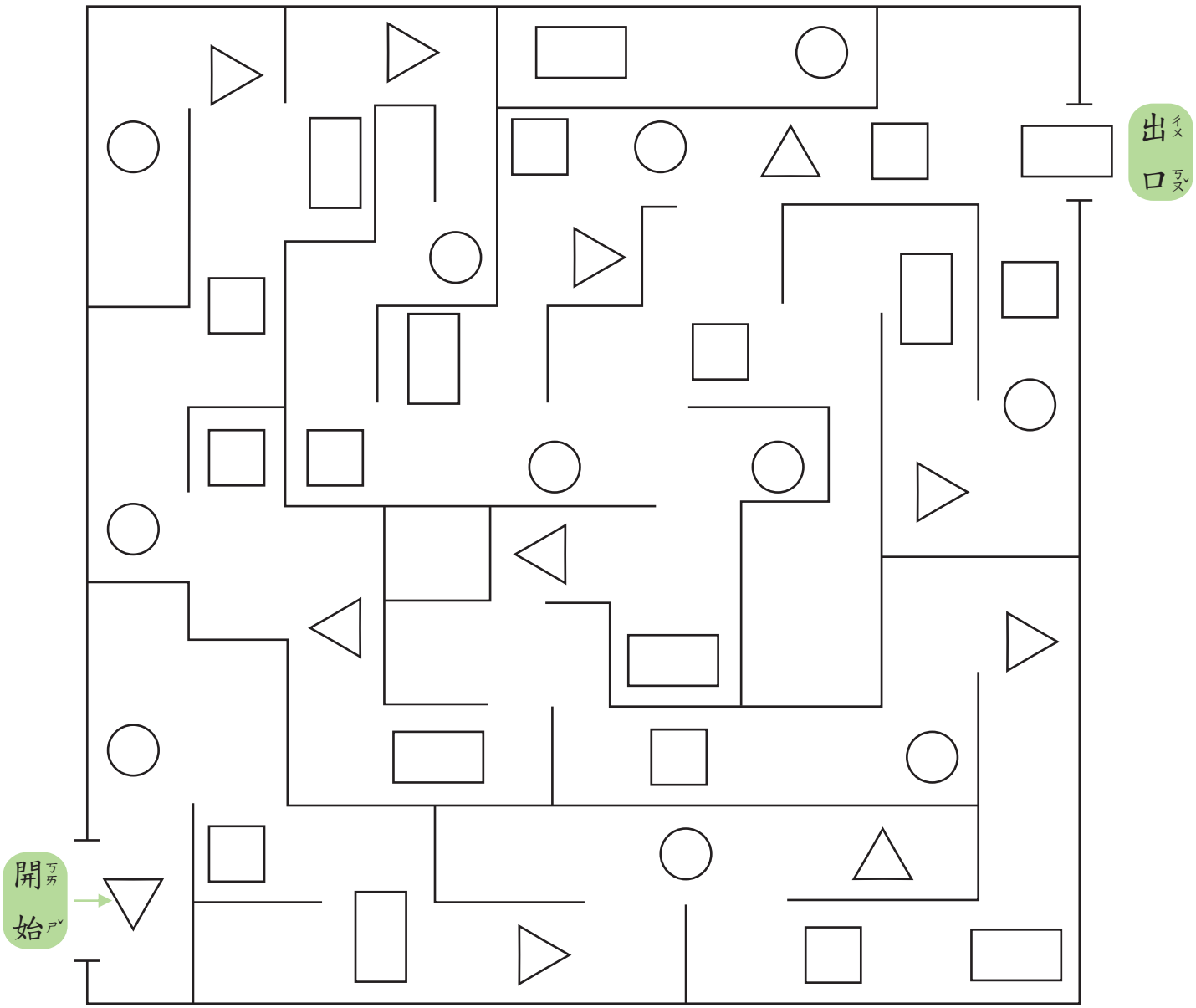

下面的圖形有這樣的規律 △ ○ □ ▭ 。
依照規律你可以走出下面的迷宮，把你走過的形狀塗上顏色。

8-2 認識平行和垂直

二年　班　號
姓名：

下圖中，沒有垂直現象的打×。

1

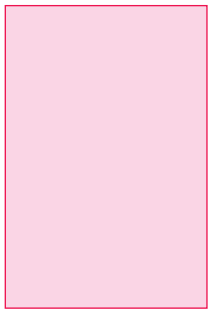

2

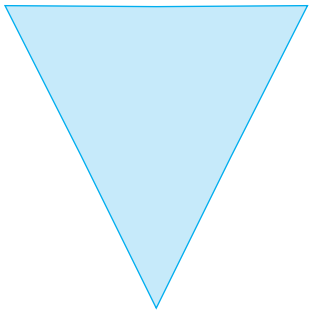

3

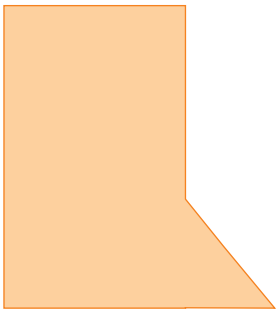

4

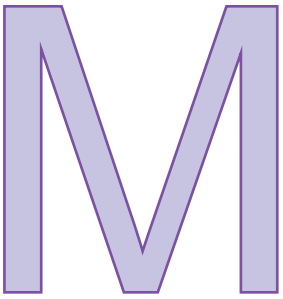

5

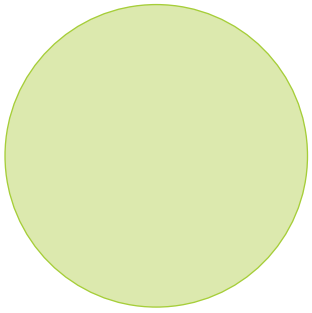

6

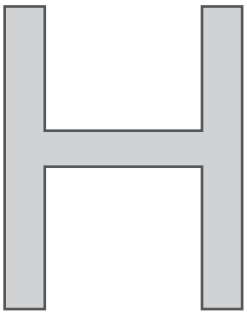

7

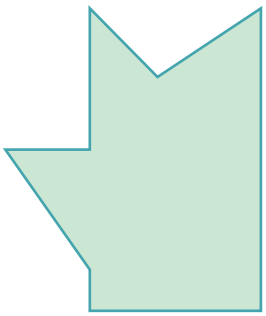

8

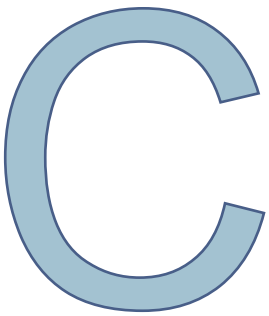

9

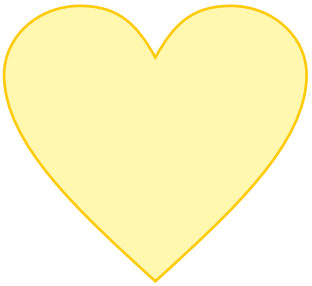

8-3 圖形的大小比較

二年　班　號
姓名：

循環的帶子。

小可要做一些帶子，每條帶子都有一個規律，請你把這條帶子的下兩個圖案畫在□裡。

1

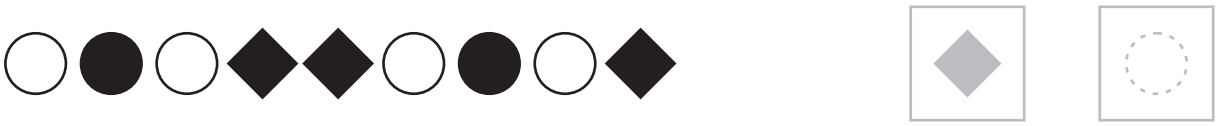

2

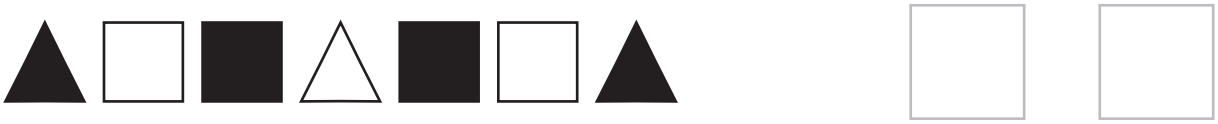

3

8680868086

4

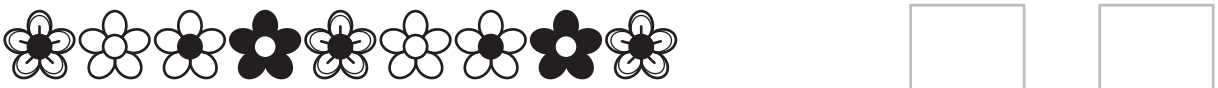

5

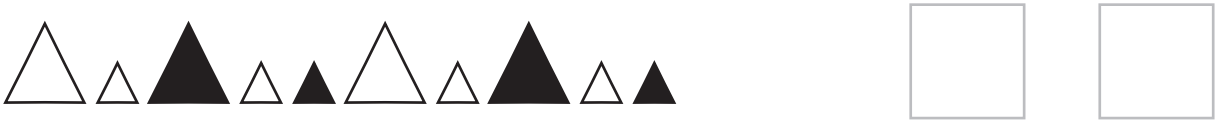

6

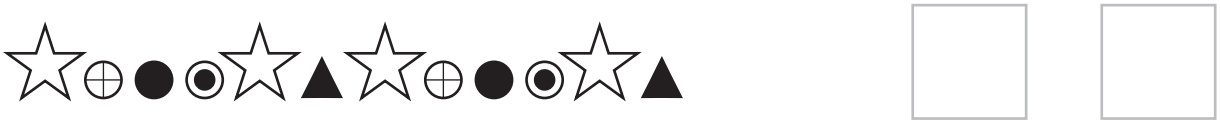